Name _____ Date _____

Telling Time: Writing Time

Write the time shown on these clocks.

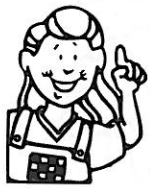

Remember, the short hand is the hour hand, and the long hand is the minute hand.

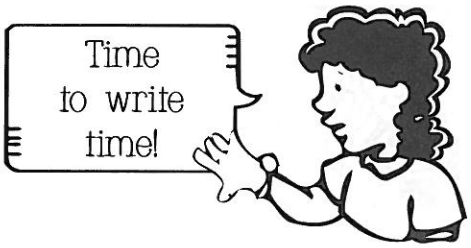

1. 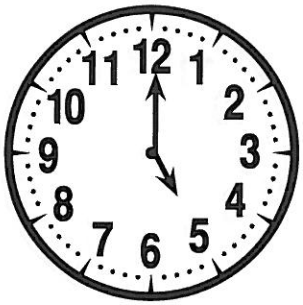

5 : 00

2. 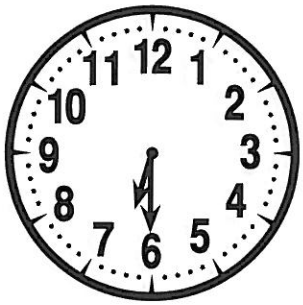

_____ : _____

3. 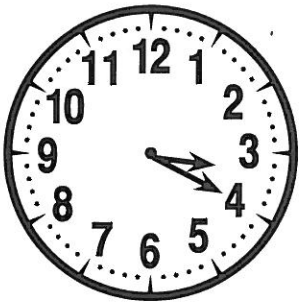

_____ : _____

4. 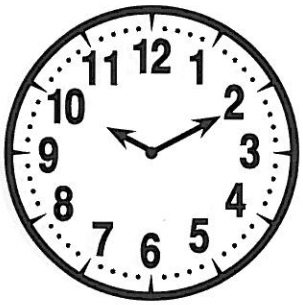

_____ : _____

5. 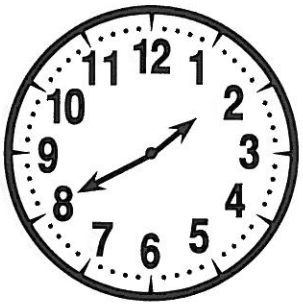

_____ : _____

6. 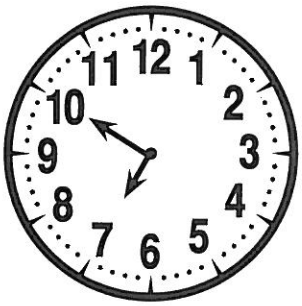

_____ : _____

7. 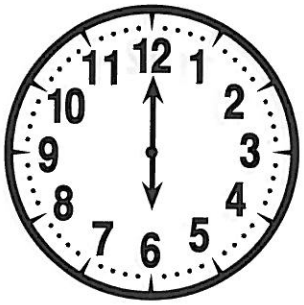

_____ : _____

8. 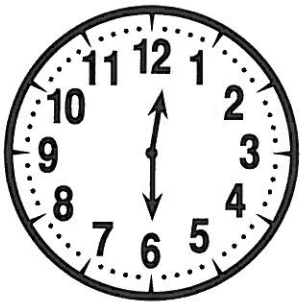

_____ : _____

9. 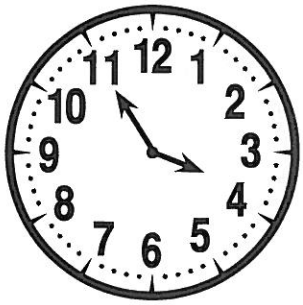

_____ : _____

© RBP Books